Due Fri., Dec 2

2011 PreAP Momentum 1

Variable	Units	Variable Name	Notes:
p (small)	kgm/s	momentum	How hard it is to stop something. Can be neg or 0.
I	kgm/s or Nsec	Impulse	Causes a change of p.

$p = mv$
$I = Ft$
$p_{net} = p_1 + p_2 \ldots$

1) * A 35 kg object has –450 kgm/s of momentum. Calculate its velocity.

2) An object has 5000 kgm/s of momentum when it is moving 25 m/s. Calculate its mass.

3) Which has more momentum? (*choose one for each*)
A. A car when going fast or slow? B. A heavy or light object going 10 m/s?

4) Which of the following has the most inertia?
A. * A car when going fast or slow? B. A heavy or light object going 10 m/s?

5)

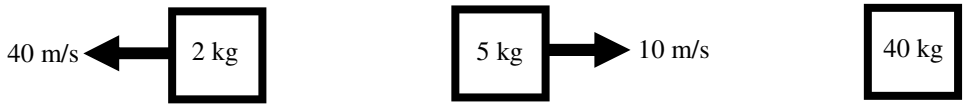

Find the momentum of each of the following objects:

A. _____ B. _____ C. _____

6) Which of the objects in #5 has the momentum with the greatest **magnitude** (*disregarding direction*)?

7) Which of the objects in #5 has the most **inertia**?

6) * Find the net momentum (total) of all of the objects in #5 above (*find Σp*).

7) A 10 kg object is 5 m/s moving to the left while a 3 kg object is going 4 m/s to the right.
(Remember that left is negative.)
A) Find the momentum of the 10 kg object (we'll call this momentum 1 or "p_1"):

B) Find the momentum of the 3 kg object (p_2):

C) Find the net momentum of both objects (Σp).

8) * A 25 kg object moving 3 m/s to the right while a 30 kg object is moving 4 m/s to the right (yes, same direction). Calculate p_{net}.

9) A 2 kg object initially going 4 m/s to the right is later going 8 m/s. Find Δv. (*Remember that Δ = final – initial.*)

10) * A 3 kg object going 6 m/s to the right ends up going 3 m/s to the left. Being careful of negatives and positives, find the change of momentum of the object.

Copyright © 2010, C. Stephen Murray

Impulse (in kgm/sec) → **I = Ft** ← Force (in N), Time (in sec)

I = Δp

***Lecture time**: In the last chapter Work caused a change of energy because the units for work are the same as for energy: joules.*

It turns out that Ft (force times time) has the same units as momentum. Therefore: an impulse causes a change of momentum.

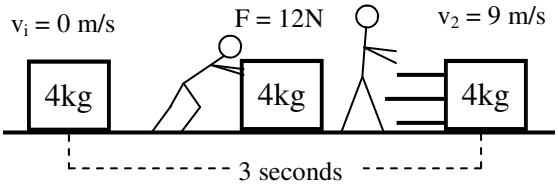

p_{before} = I = p_{after} =

11) Slim Jim pushes on a 4 kg box for 3 seconds.
   A. Under the diagram, calculate the momentum before and after and the impulse Jim gave to the box.

   B. * What does the impulse equal?

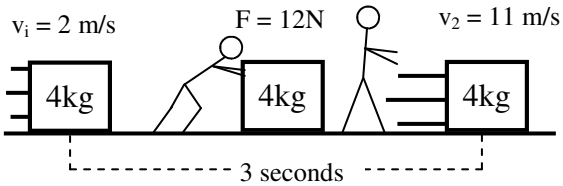

p_{before} = I = p_{after} =

12) This time Slim Jim pushes on an object that was already moving.
   A. Under the diagram, calculate the momentum before and after and the impulse Jim gave to the box.

   B. What does the impulse equal?

So, this is our equation: $\Sigma p_{before} \pm I = \Sigma p_{before}$. Again, this is the same as in energy, where: $\Sigma E_{before} \pm W = \Sigma E_{before}$.

Q1: −12.9 m/s Q4A: inertia is only about mass, so "same"
Q6: −30kgm/s (add 'em up). Q8: 195 kgm/s Q10: −27kgm/s = $p_{final} - p_{initial}$
Q11B: I = p_{final}

Copyright © 2010, C. Stephen Murray